NAME _____ DATE _____

ADDITION WORD PROBLEMS

Questions based on thinking and understanding.

1) There are 8 biscuits in the tin and some biscuits are added. The total biscuits in the tin are 10?

a)

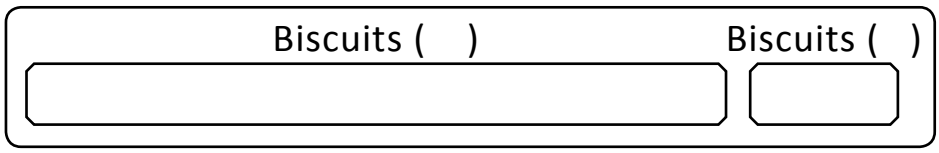

Draw a picture to help you solve the problem.

Total biscuits (10)

10 – __ = __

b)

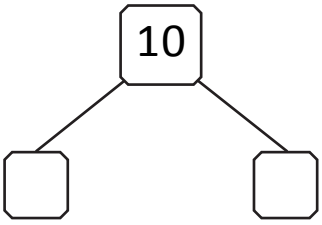

Draw a complete number bond that goes with this story.

c) Write an addition sentence to match the story.

__ + __ = 10

---

2) There are 4 books on the table, and some book were brought and put on the table. Now the total books are 9?

a)

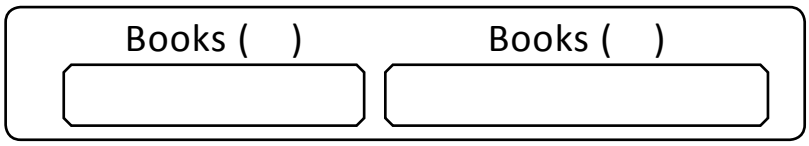

Draw a picture to help you solve the problem.

Total books (9)

9 – __ = __

b)

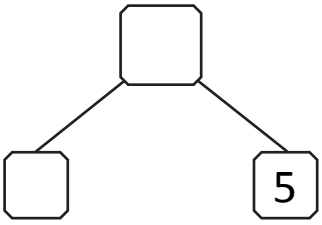

Draw a complete number bond that goes with this story.

c) Write an addition sentence to match the story.

__ + __ = 9

edubuzzkids.com © 2013. All Rights Reserved.